Diploma Programme
Programme du diplôme
Programa del Diploma

Geography
Higher level and standard level
Paper 2 – resources booklet

Wednesday 7 November 2018 (morning)

Instructions to candidates

- Do not open this resources booklet until instructed to do so.
- Use the resources as appropriate to the questions in paper 2.

8818 – 5204

7 pages

© International Baccalaureate Organization 2018

International Baccalaureate
Baccalauréat International
Bachillerato Internacional

https://xtremepape.rs/

Option A — Freshwater – issues and conflicts

2. The map extract shows part of the Sagarmatha National Park in Nepal. The scale is 1:50 000 and the contour interval is 40 metres.

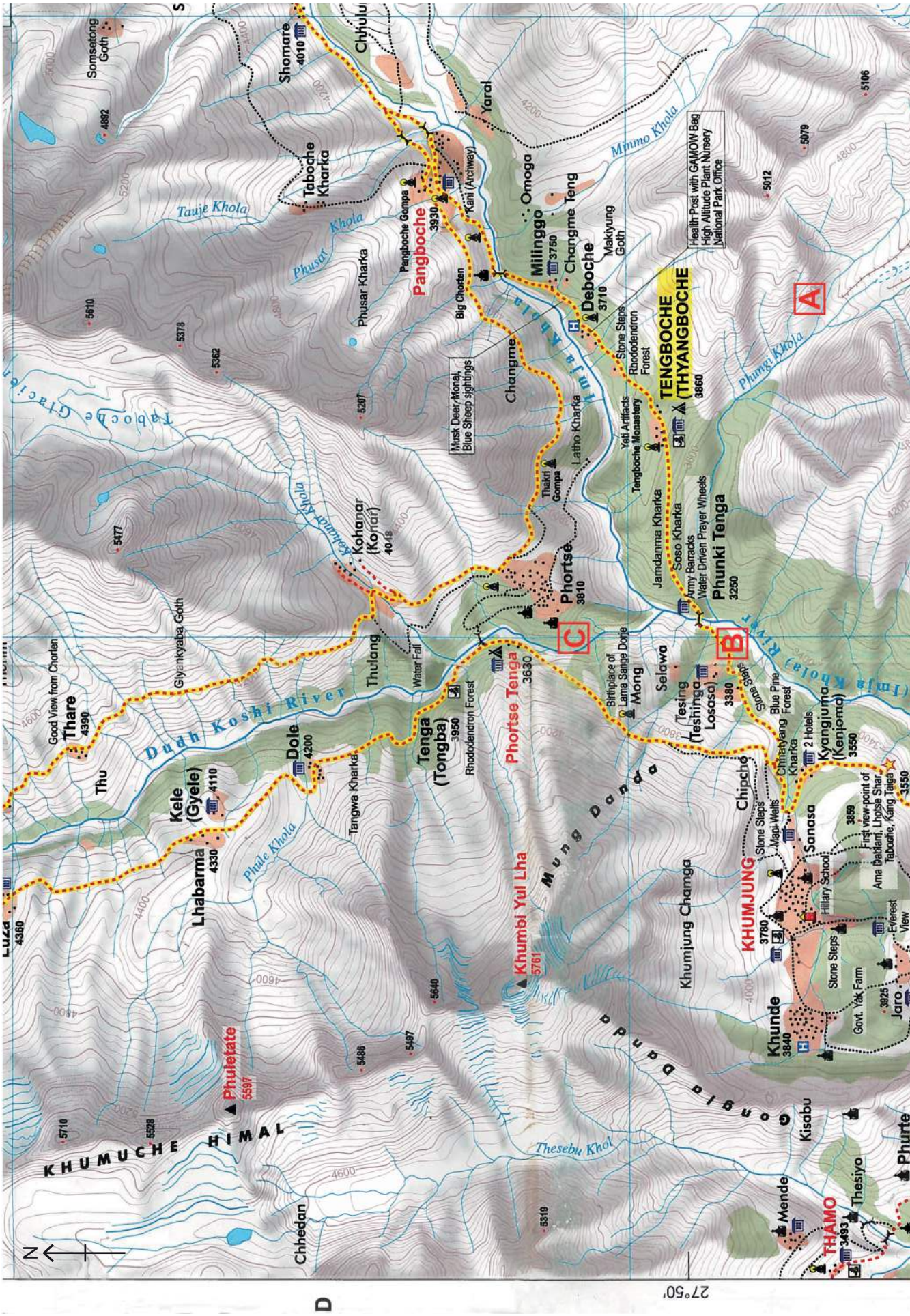

https://xtremepape.rs/

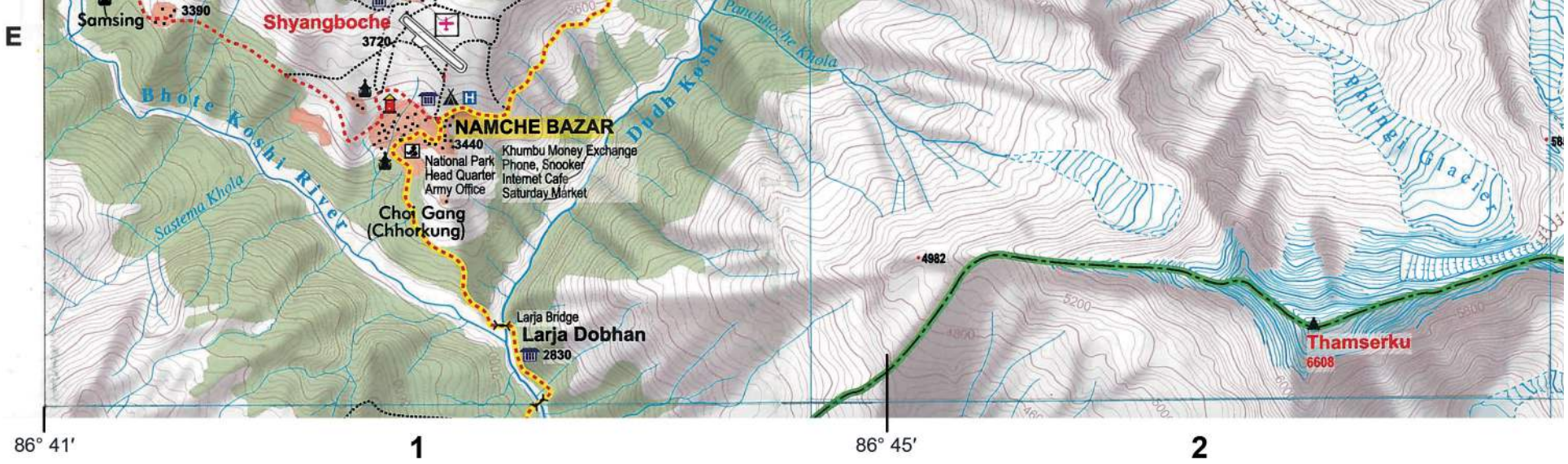

Key:

International boundary	5106 Height in metres
National park boundary	Peak, Pass
Climbing route	Settlement
Main trekking route	Check point
Minor route	Airport
Post office	River, Bridge, Lake
Temple, Monastery, Chorten	Cultivation, Forest
Health post	Sand, Rock
Hotel, Inn	Glacier
Campsite	Contour lines

[Source: © National Geographic Maps, 2014]

https://xtremepape.rs/

Option B — Oceans and their coastal margins

4.

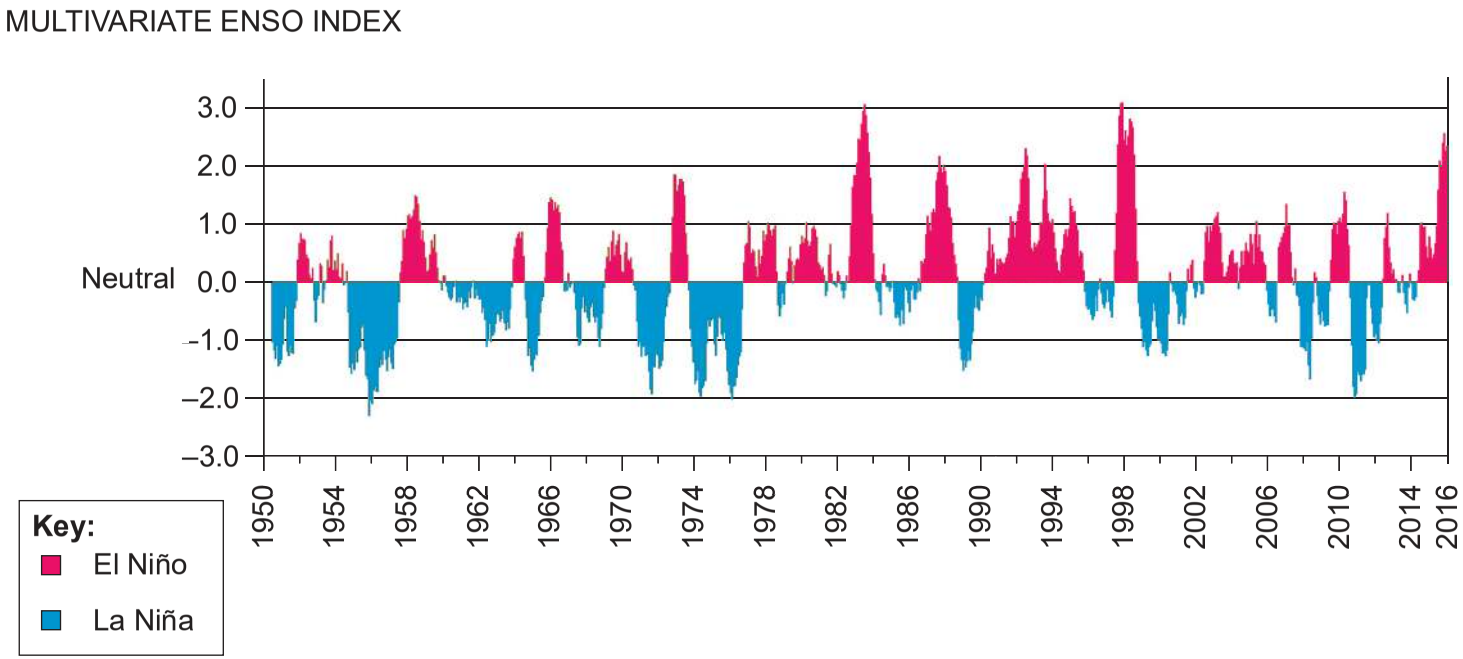

The graph shows the relative strength of El Niño and La Niña events from 1950 to 2016.

[Source: Adapted from *Topics Geo – Natural catastrophes 2015: Analyses, assessments, positions*. 2016 issue © Copyright 2000–2018 Münchener Rückversicherungs-Gesellschaft Aktiengesellschaft in München ("Munich Re"). All rights reserved.]

https://xtremepape.rs/

Option C — Extreme environments

5.

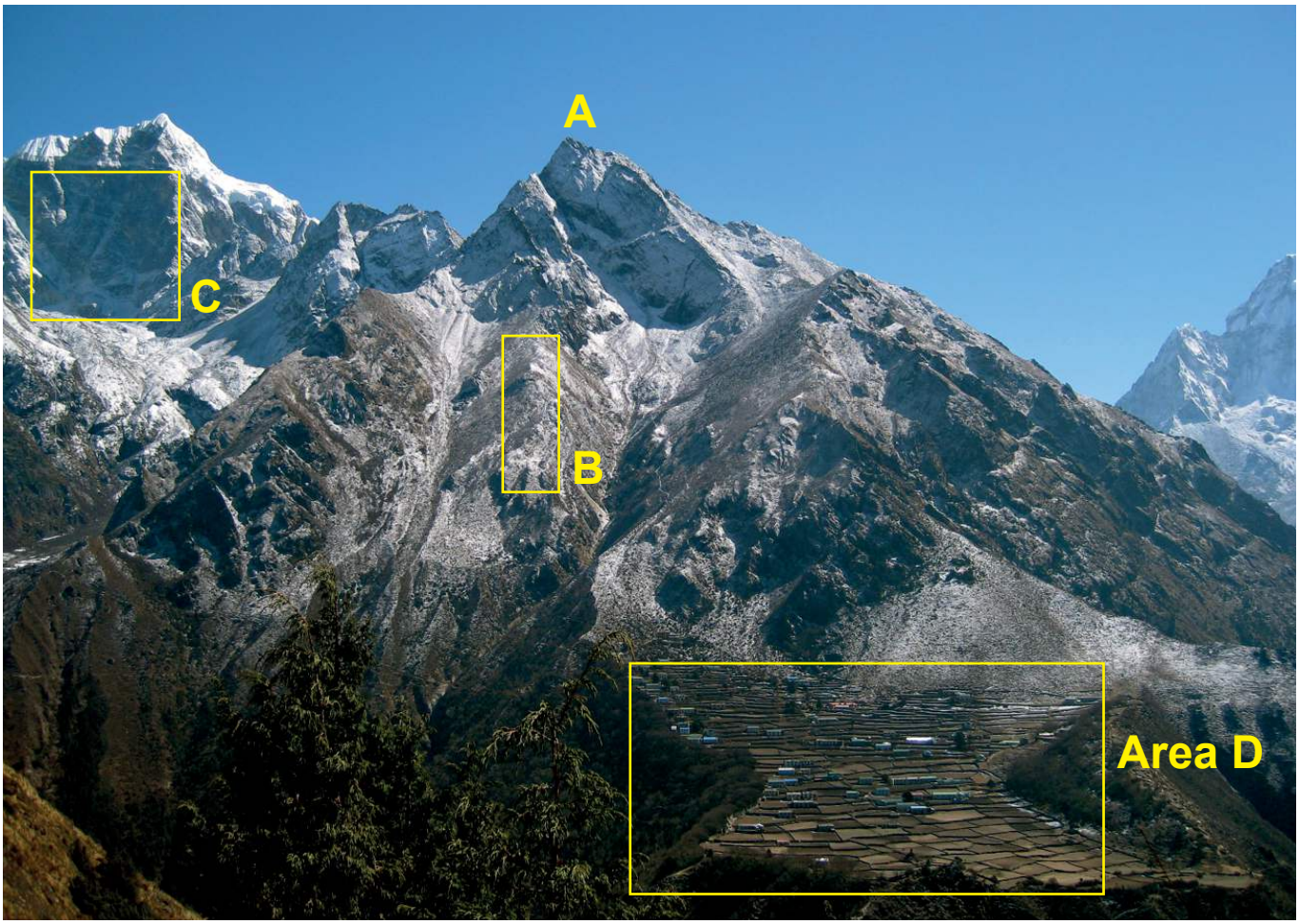

The photograph shows part of the Himalaya in the Everest region of Nepal in summer.

[Source: © International Baccalaureate Organization 2017]

https://xtremepape.rs/

Option D — Hazards and disasters – risk assessment and response

7. The map shows the rainfall in Indian states for the 2014 monsoon season compared to the long-term average for the monsoon season.

Removed for copyright reasons

https://xtremepape.rs/

Option F — The geography of food and health

11. The map shows average daily calorie intake by country.

Removed for copyright reasons

https://xtremepape.rs/